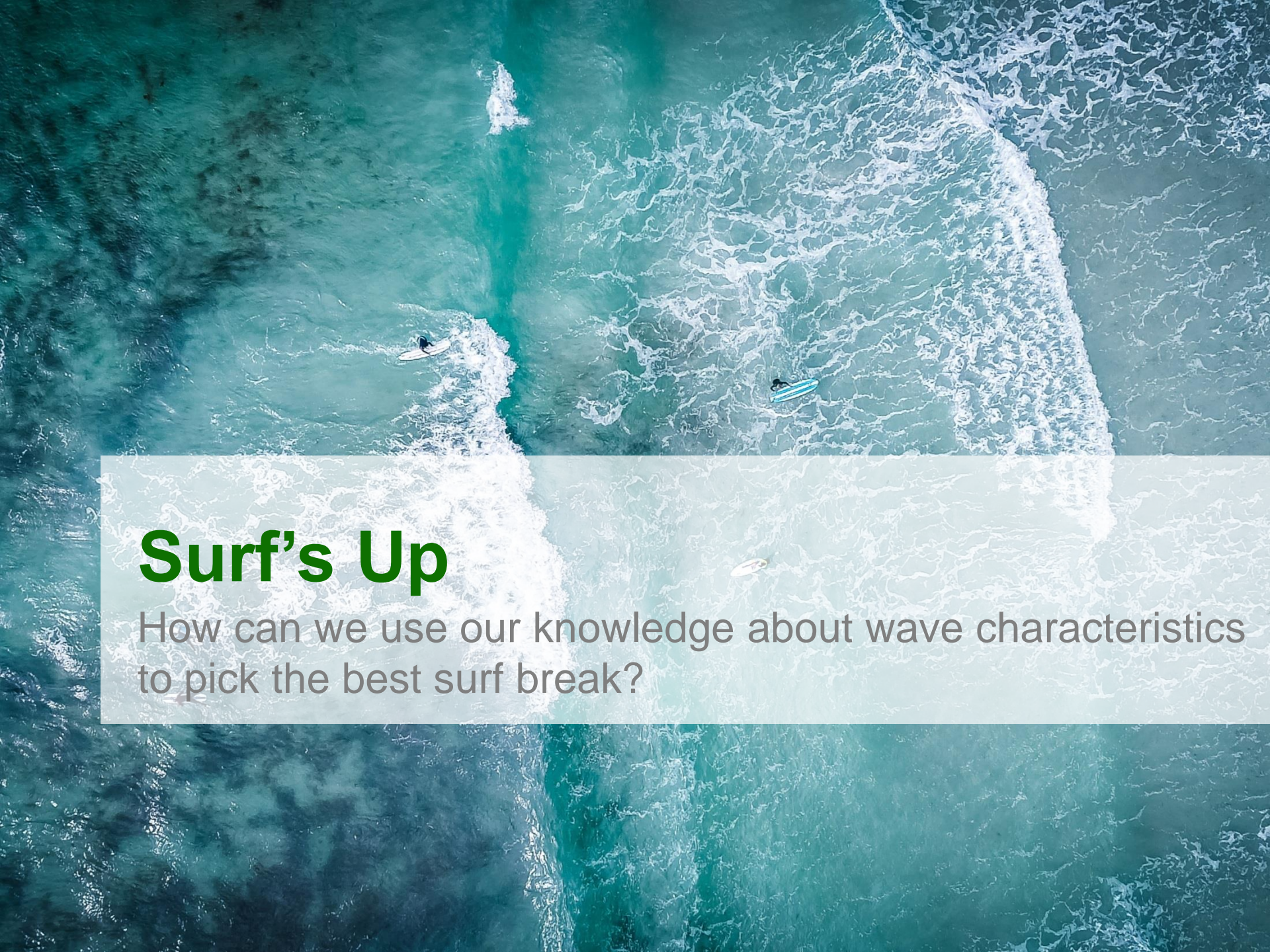

Surf’s Up

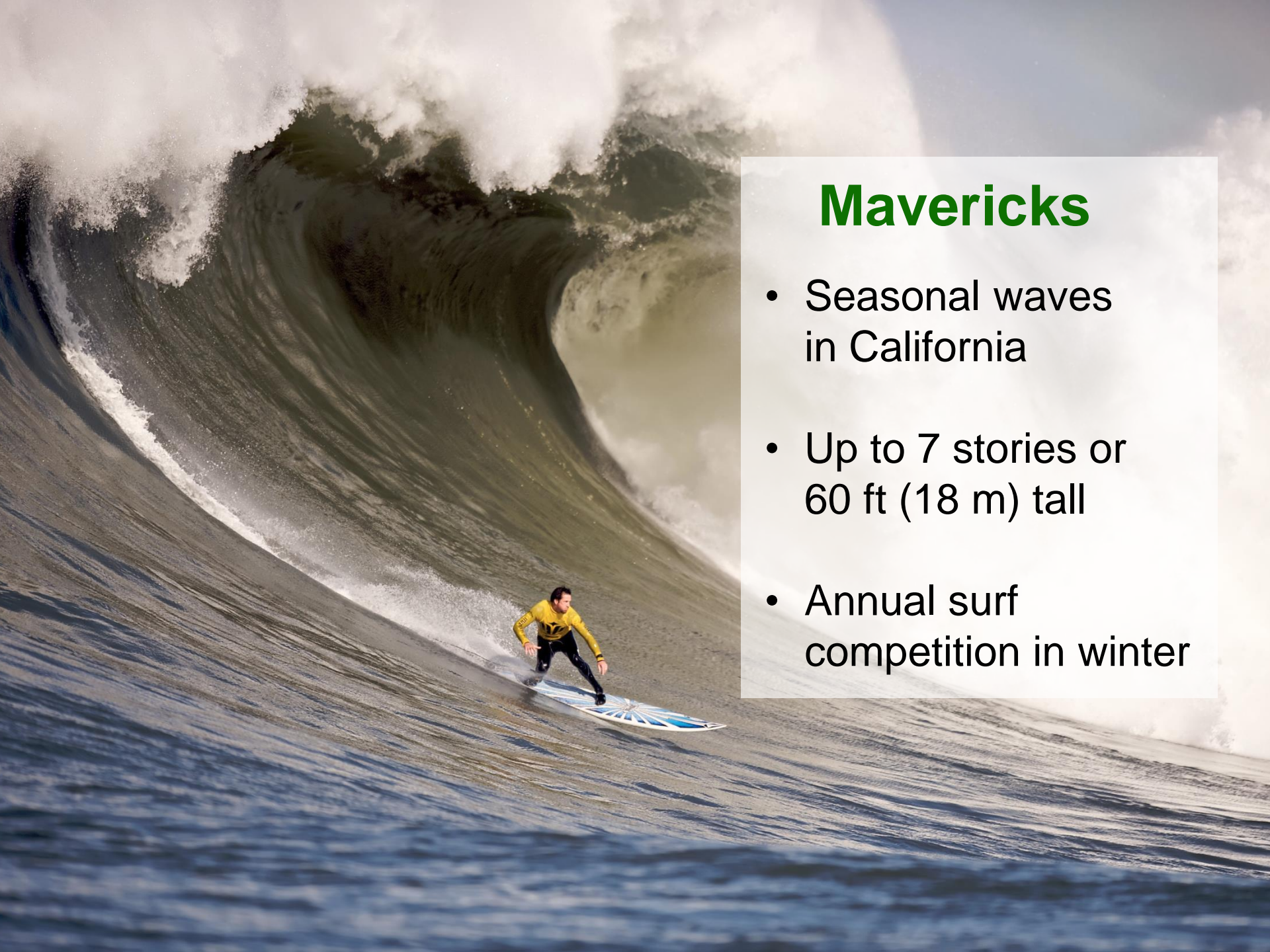

How can we use our knowledge about wave characteristics to pick the best surf break?

Mavericks

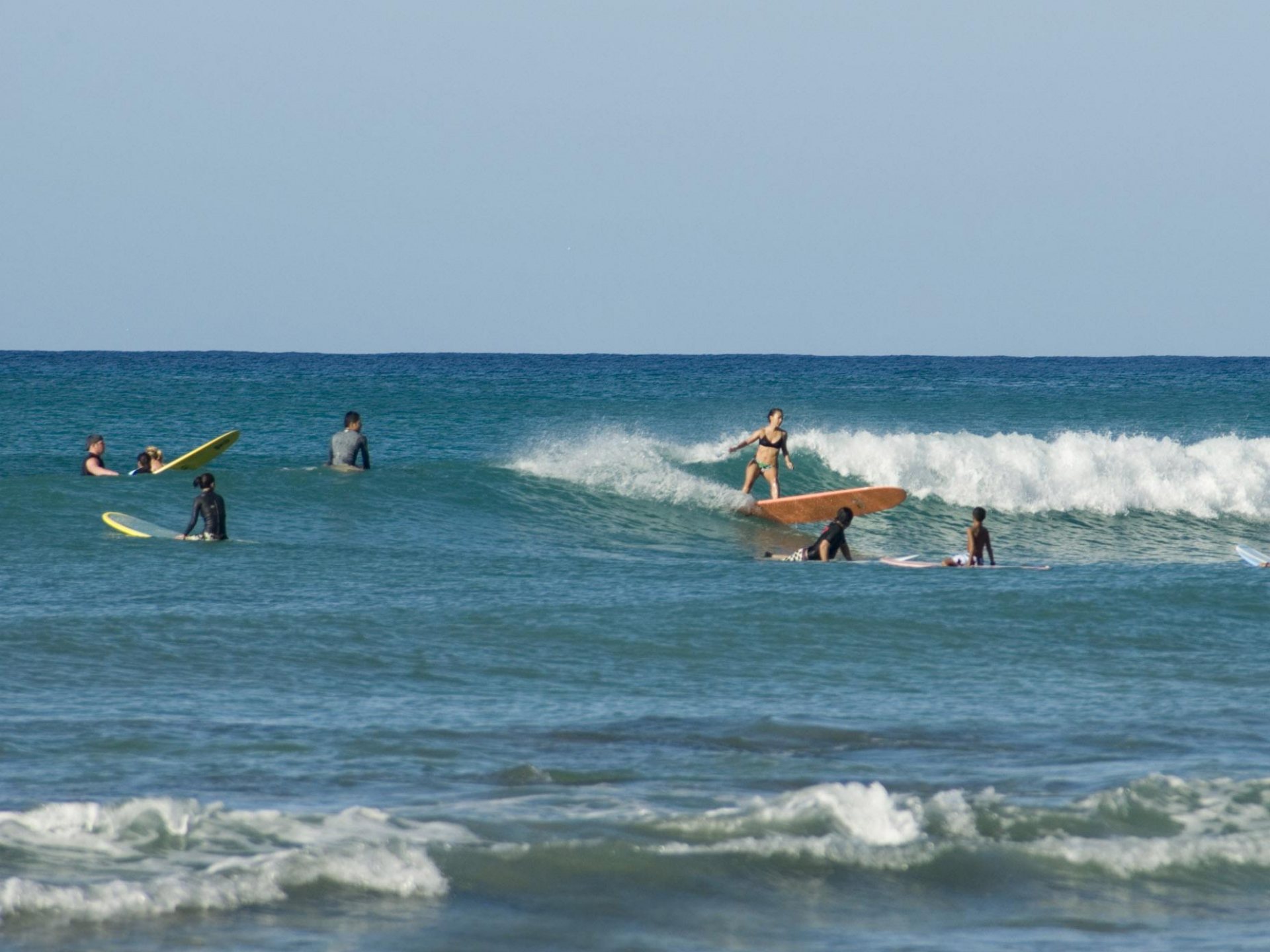

- Seasonal waves in California
- Up to 7 stories or 60 ft (18 m) tall
- Annual surf competition in winter

Surf Challenge

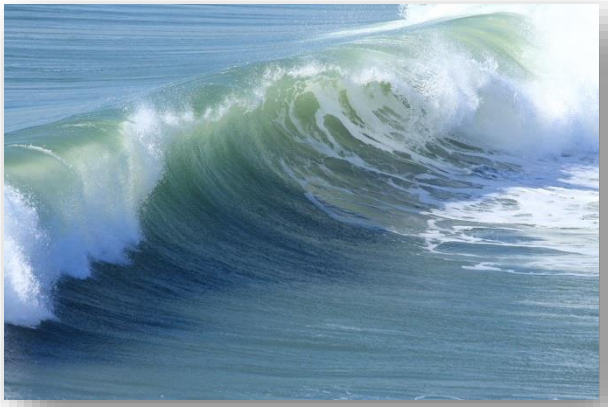

You and your friends are trying to decide what break to surf.

- One break has a wave height of 8 feet and a period of 8 seconds.
- A second break has a wave height of 4 feet and a period of 4 seconds.

Which break do you choose and why?

Satellites Forecast Surf Conditions

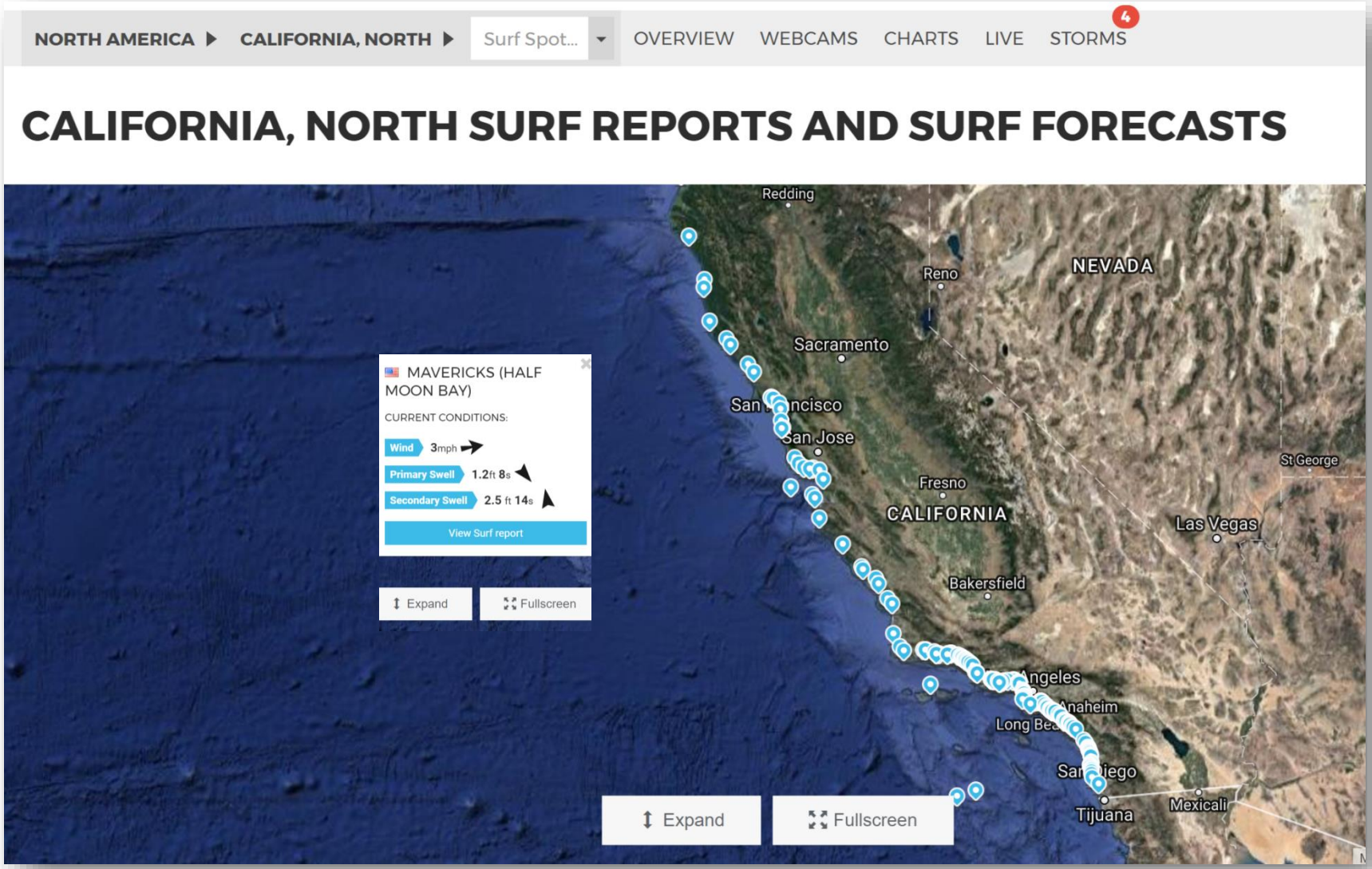

Example of Surf Report

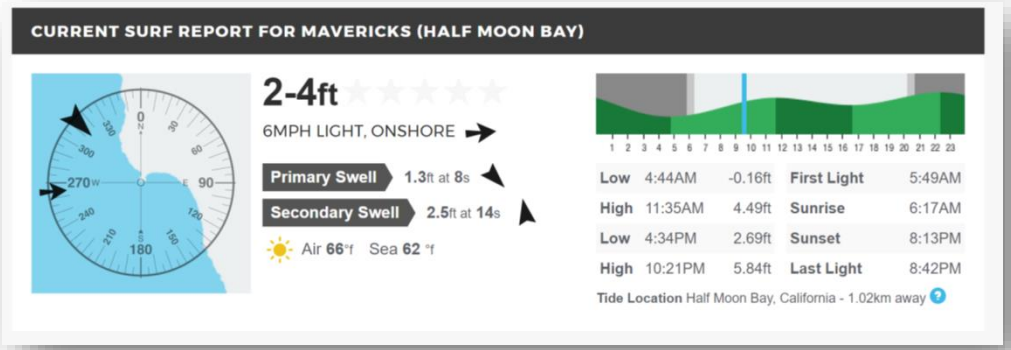

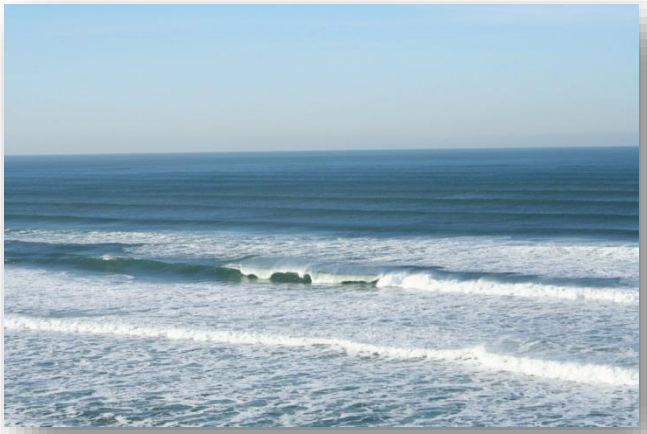

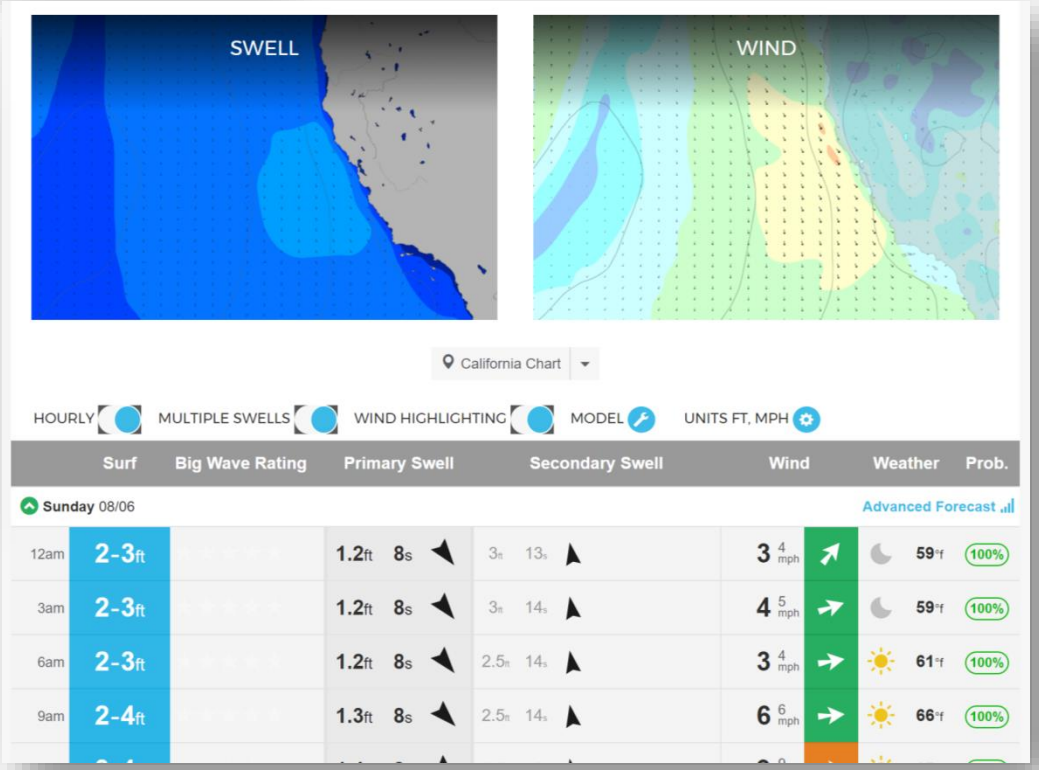

Maverick’s Surf Report

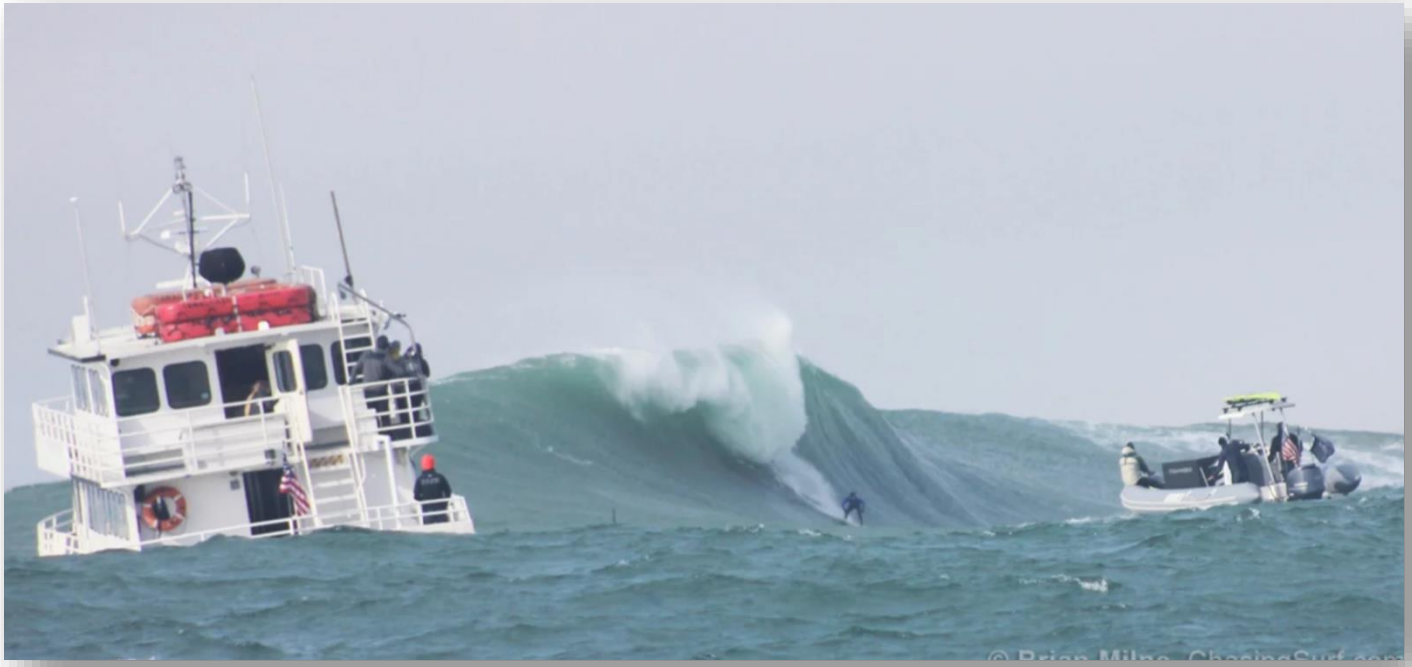

MAVERICKS (HALF ...

11th February 2016

18-28ft **9ft** **19s** **7** 8 mph

Types of Waves

Transverse

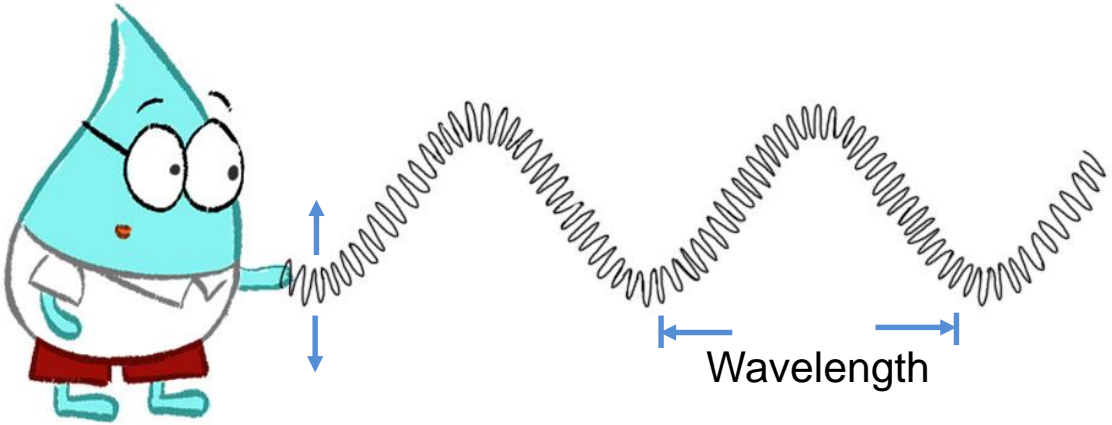

Longitudinal

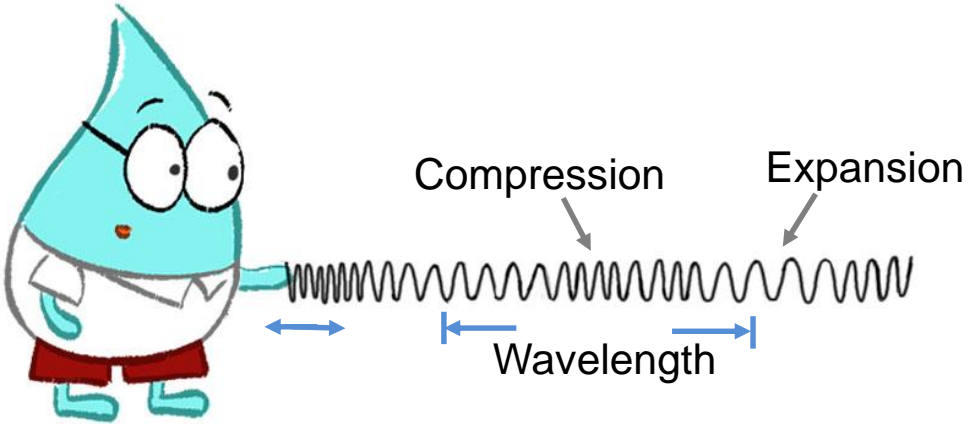

Surface

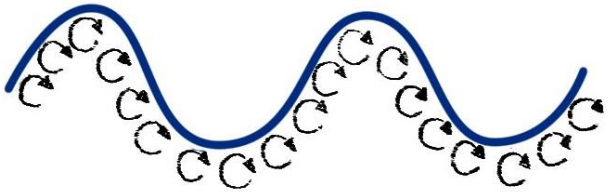

Wave Characteristics

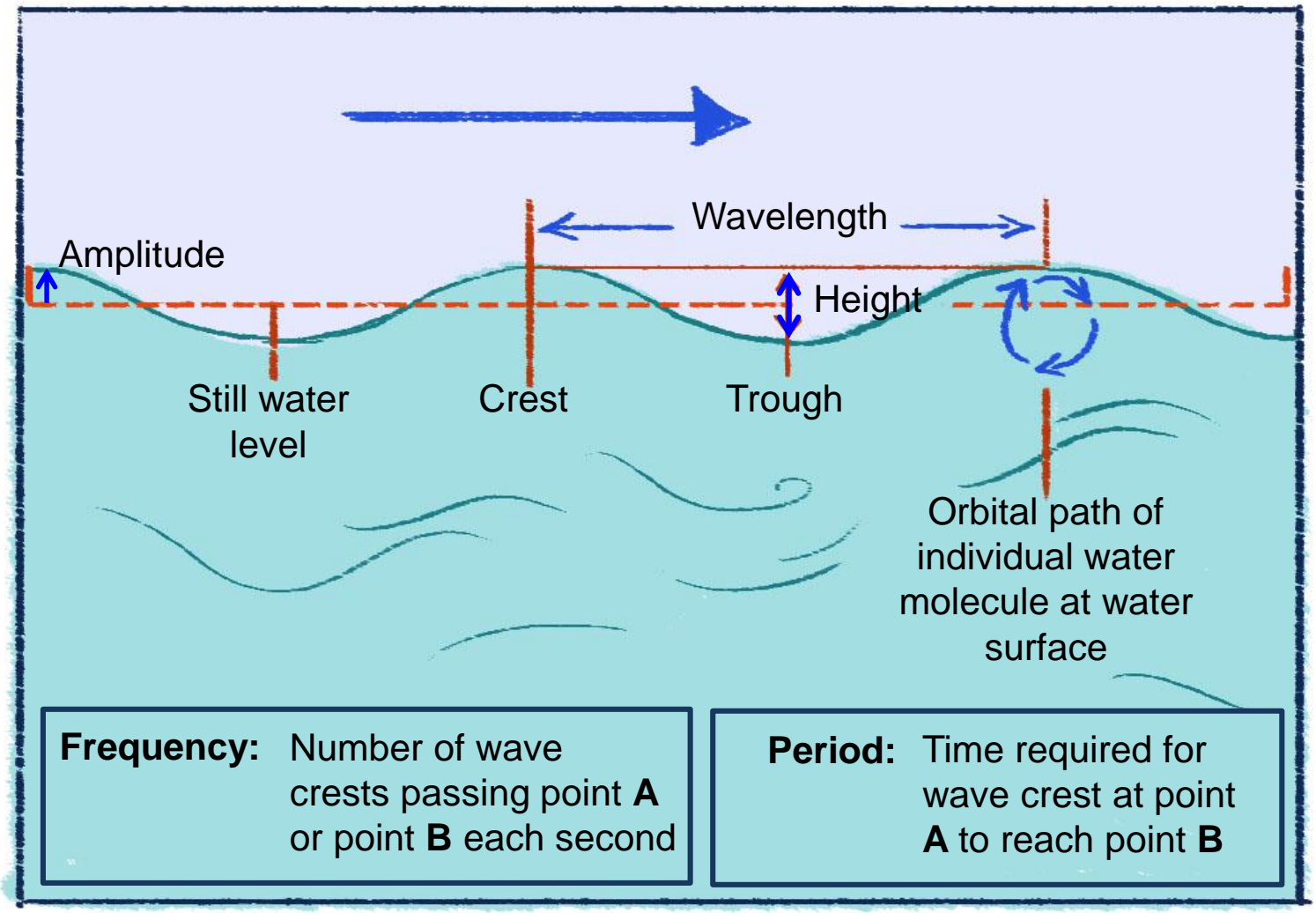

Frequency: Number of wave crests passing point **A** or point **B** each second

Period: Time required for wave crest at point **A** to reach point **B**